Surface Area of Prisms and Pyramids

	Geometric Solid		
	Rectangular Prism	**Triangular-Based Prism**	**Square-Based Pyramid**
3-D Sketch	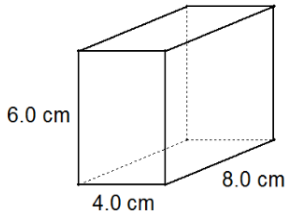	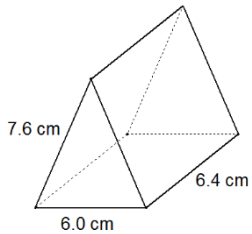	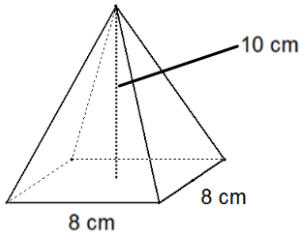
Number of Faces			
Net			
Surface Area			

1. For each object, draw and label a net, then find the surface area.

a)

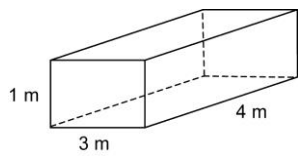

b)

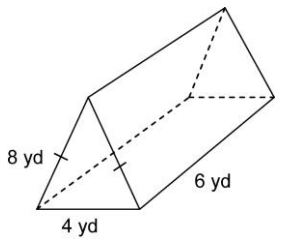

c)

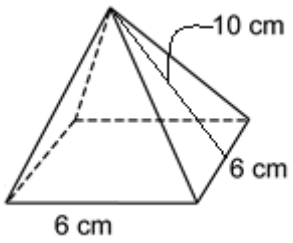

d)

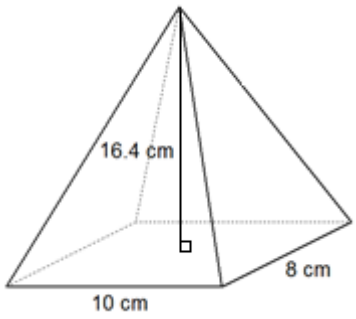