Date: _____

Learning Goal

A Rough Sketch

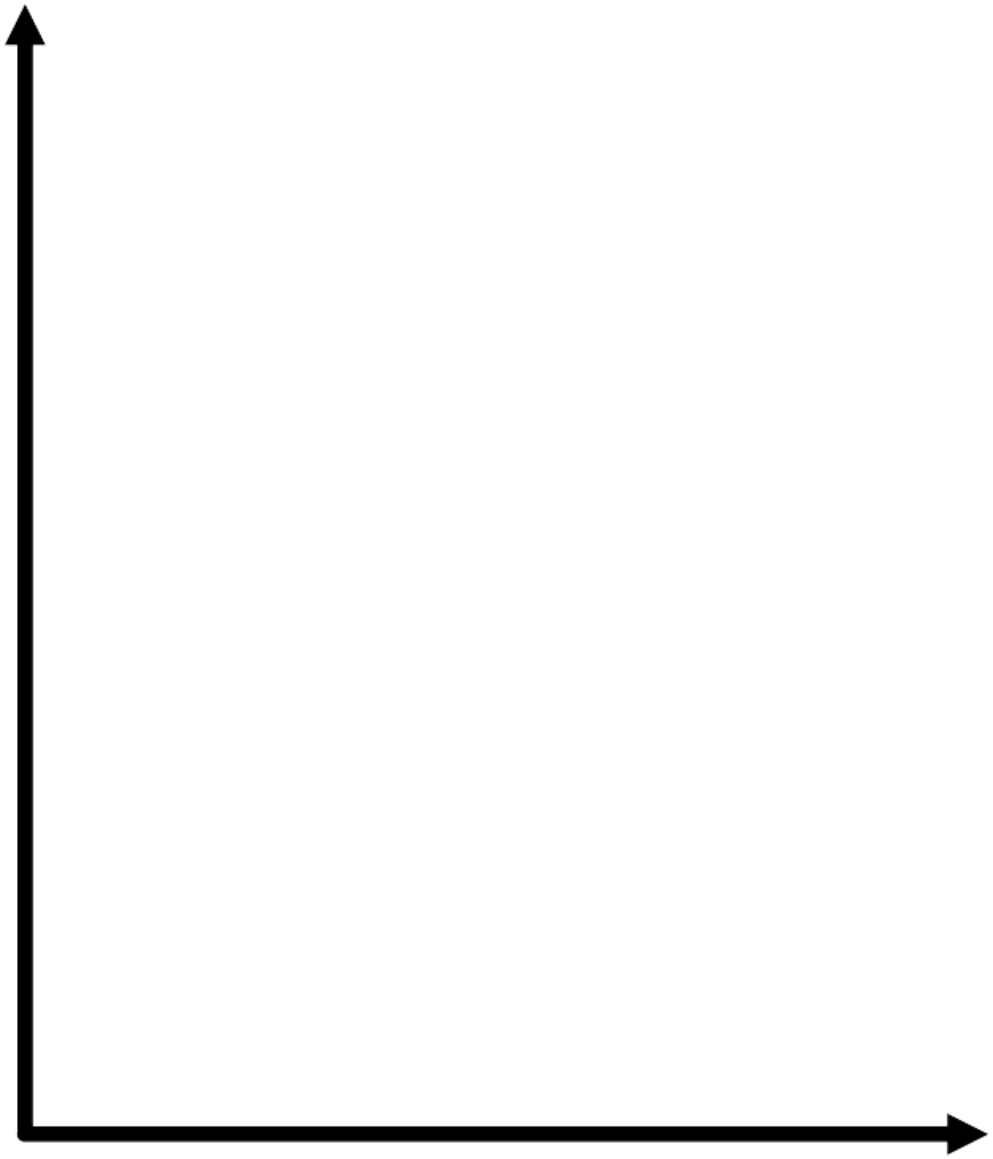

The balance of a bank account starts at $25.
Each week you deposit $10.

Linear Quadratic Neither

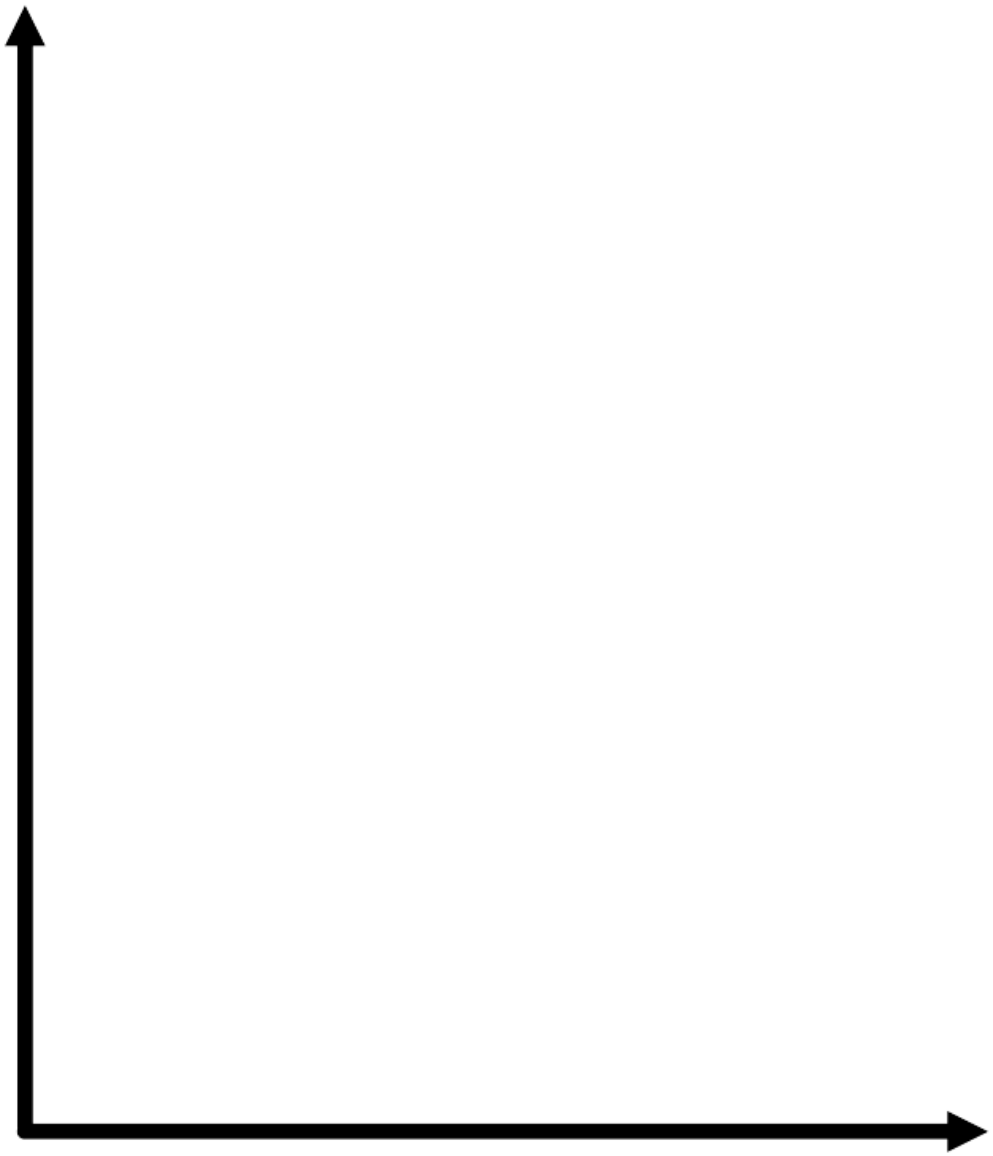

The path of a football thrown in an open field.

Linear Quadratic Neither

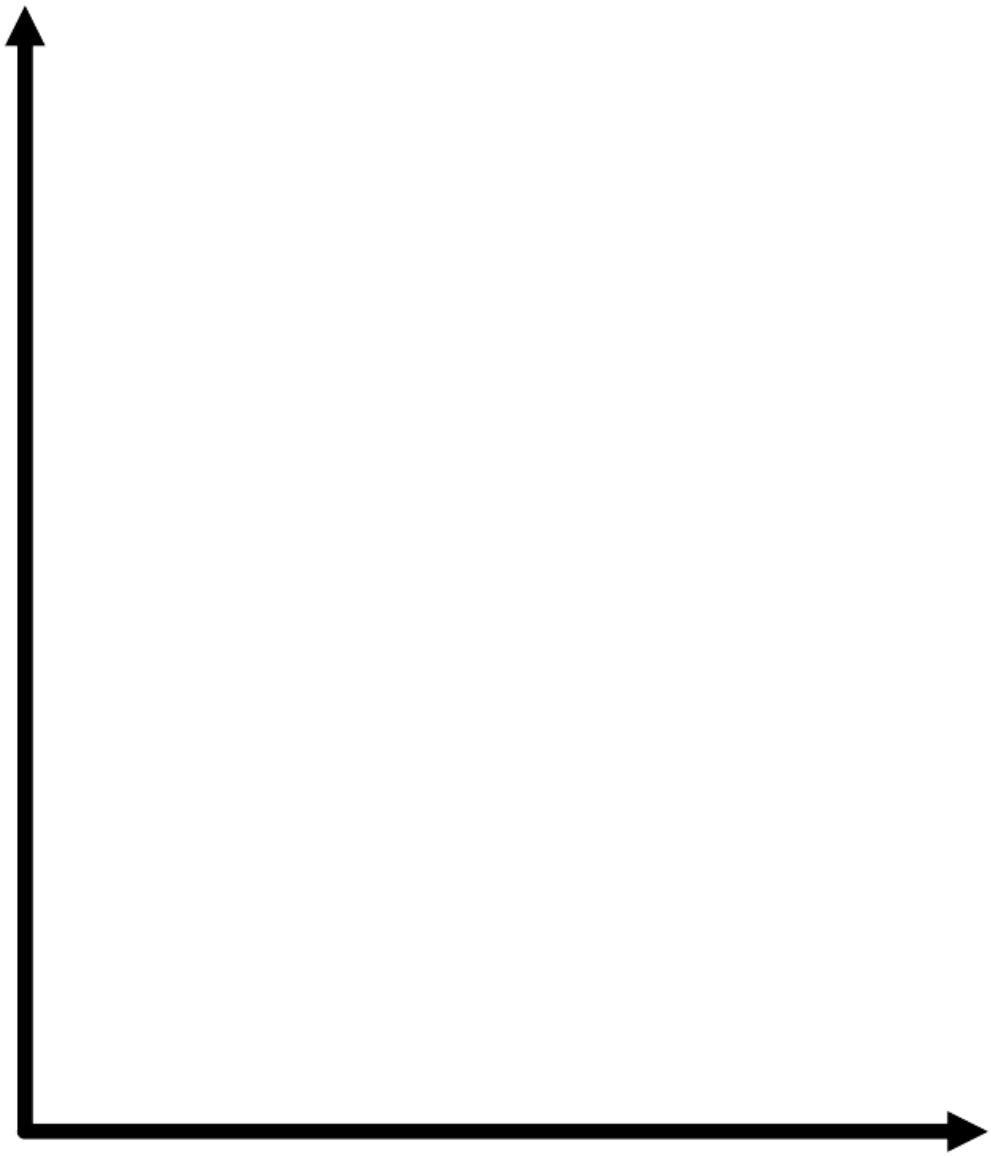

The number of pencils Mr. Gilbert has if he starts with 50 and his 3Cs take 2 each day.

Linear Quadratic Neither

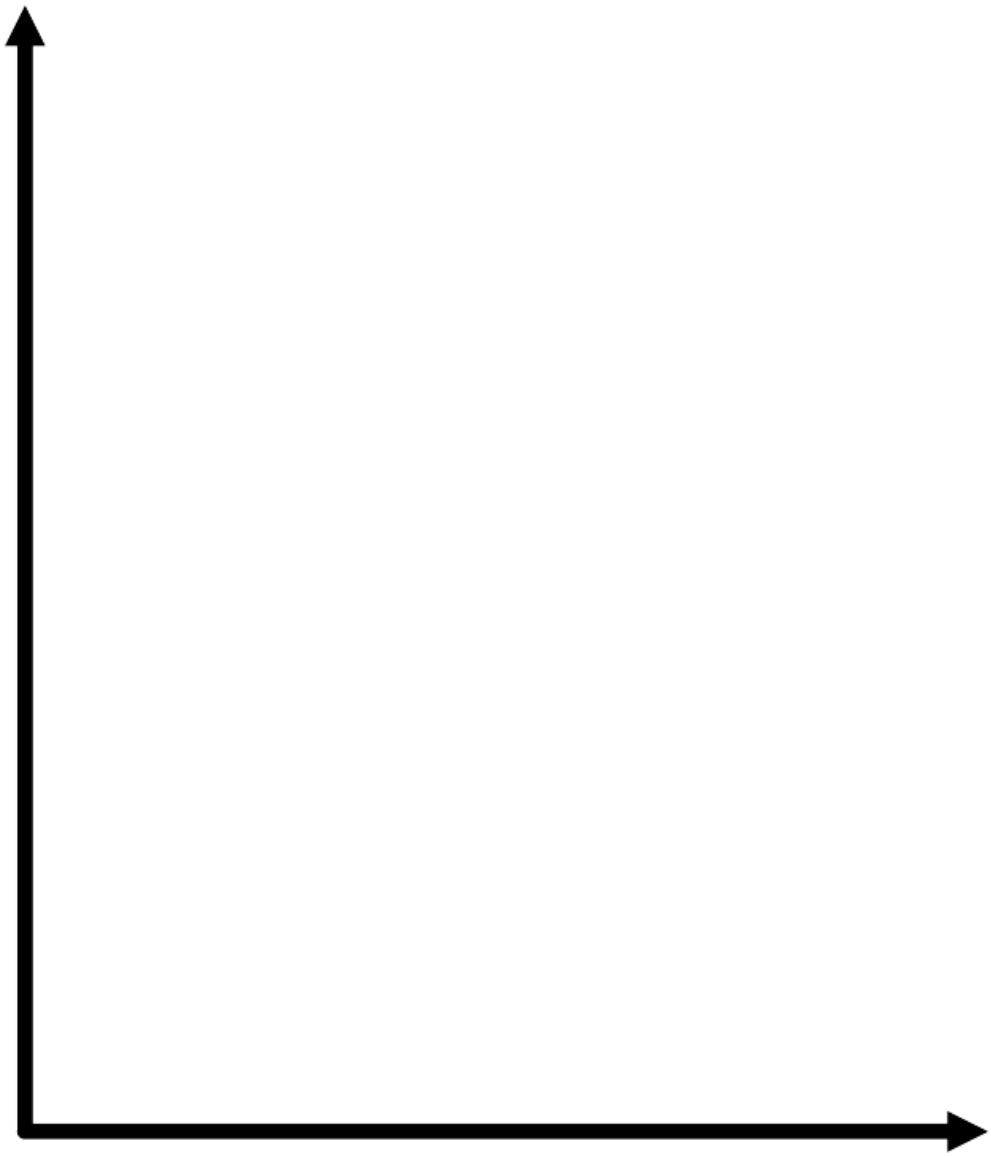

The speed of a penny dropped from a building.

Linear Quadratic Neither

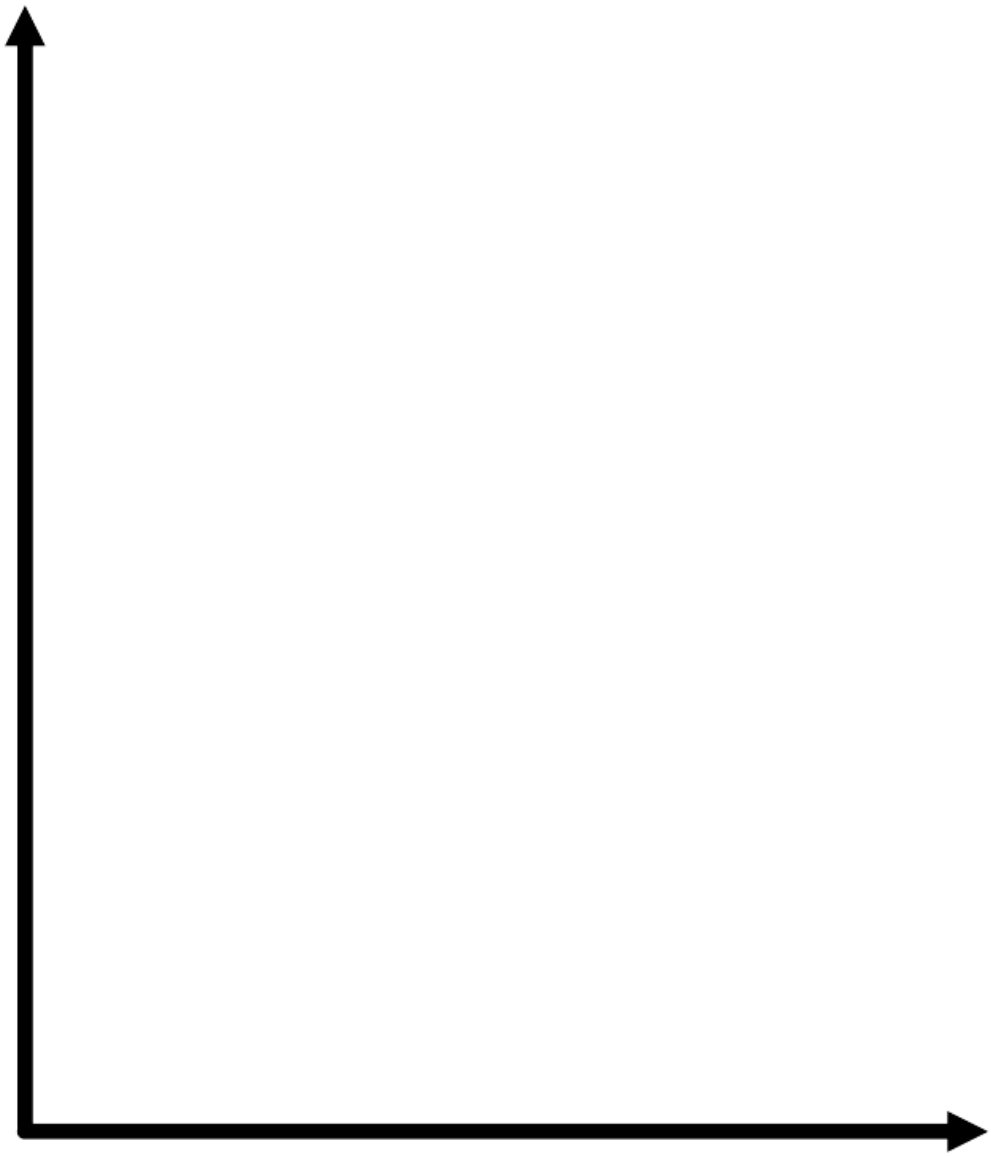

The number of people who have heard a rumour spread online over time.

Linear Quadratic Neither

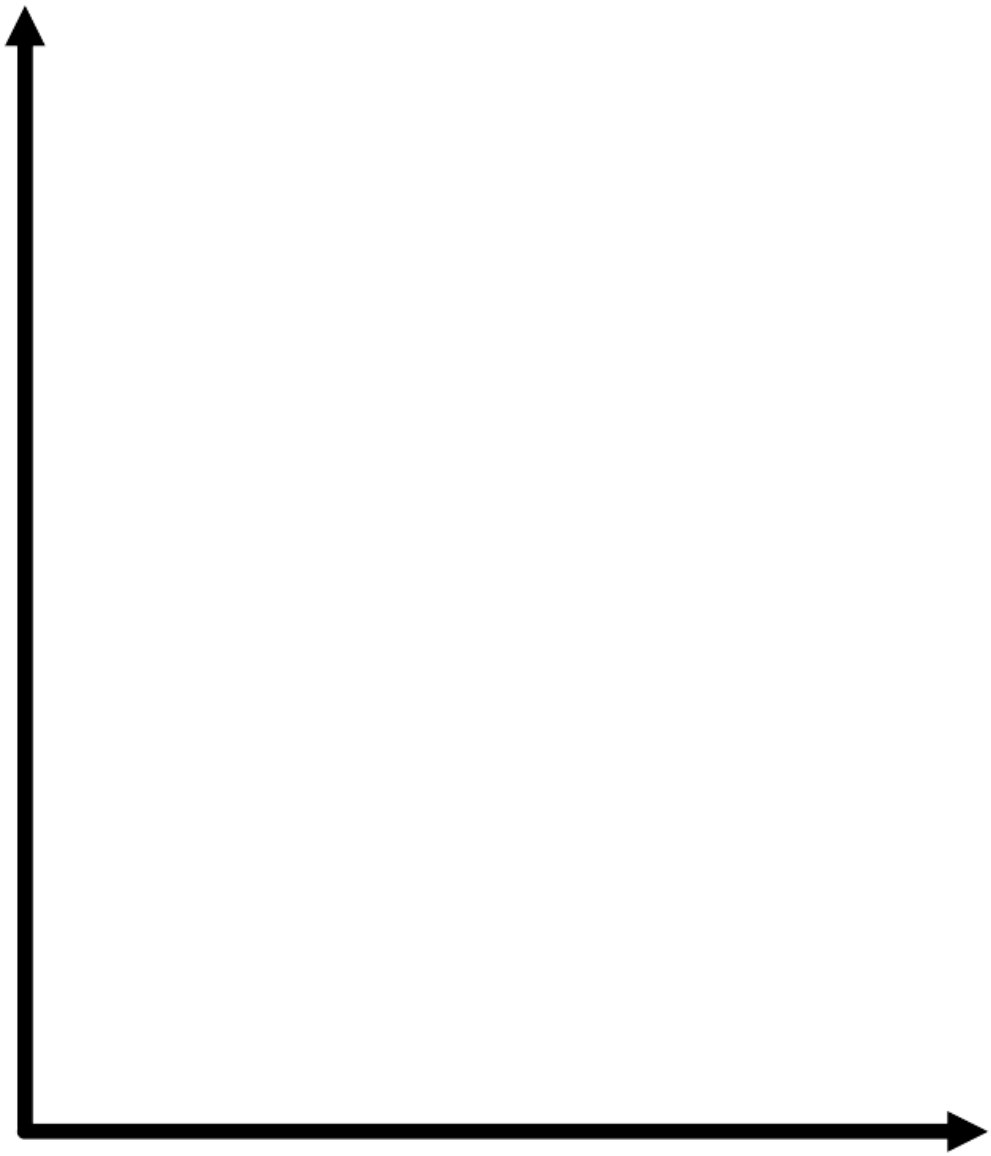

The number of people who are sick with a particular cold or flu in the school.

Linear Quadratic Neither

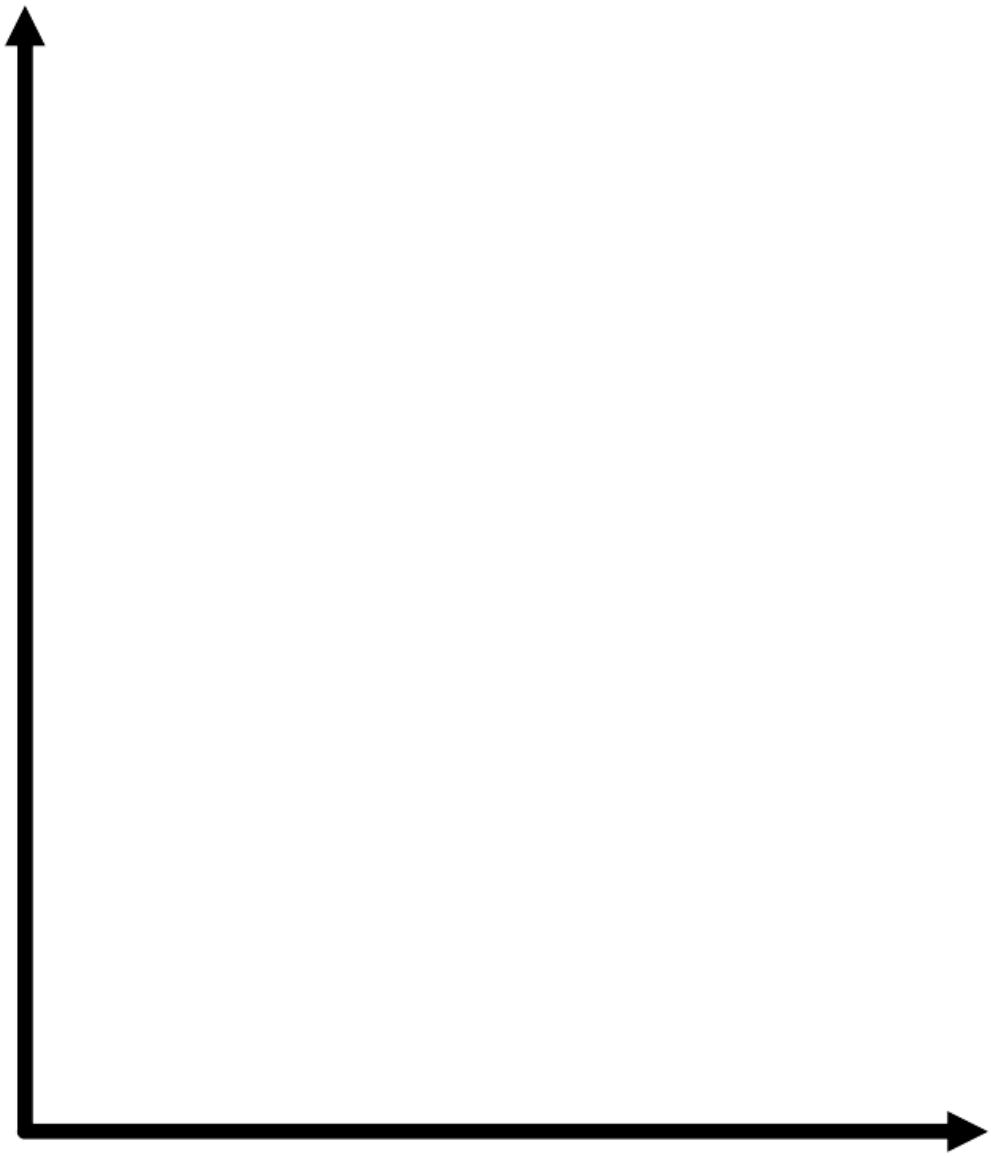

The amount of money you have if you start with a dollar and double it each day.

Linear Quadratic Neither

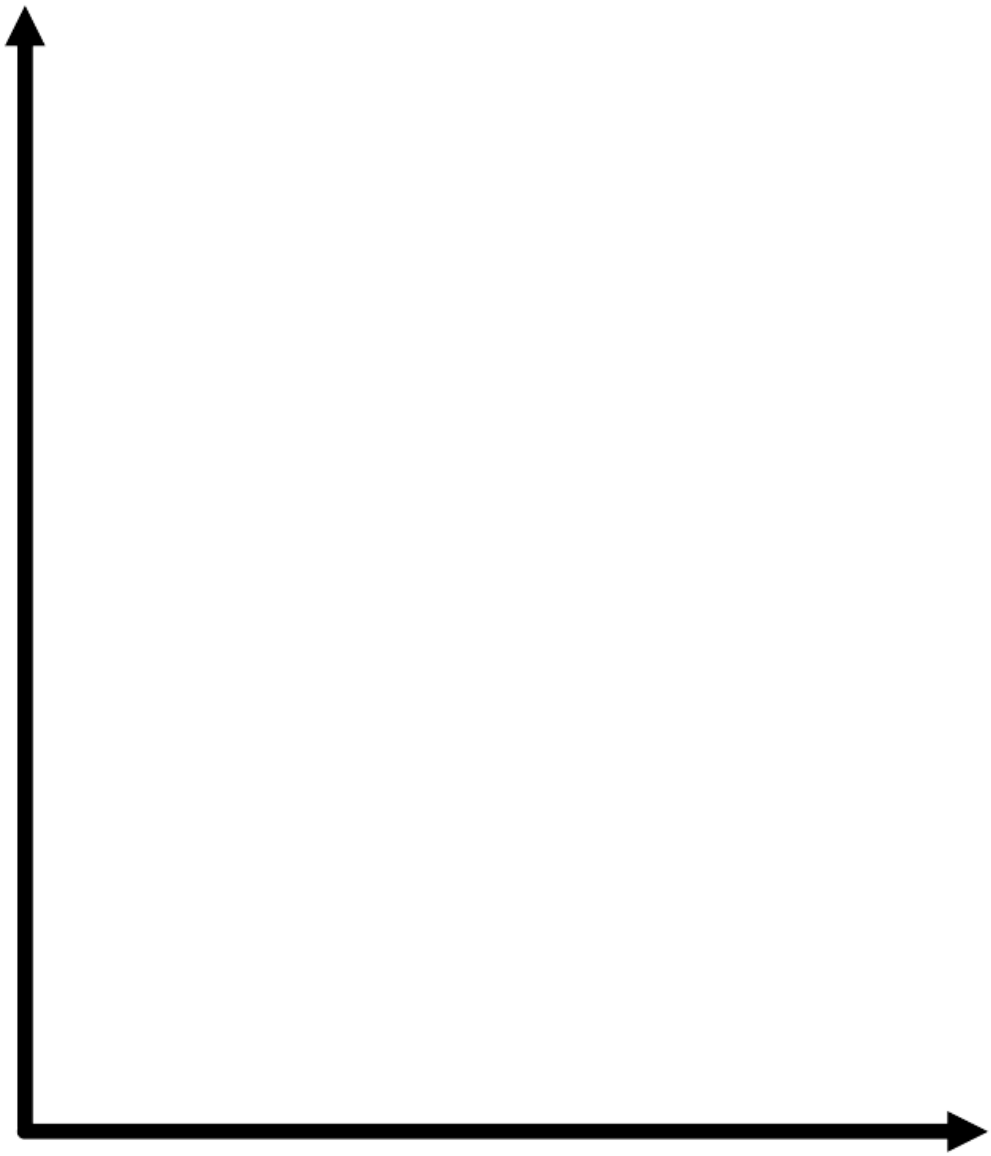

The temperature of a cup of boiling water that is allowed to cool over time.

Linear Quadratic Neither

Exponential Relations...

The graph of an exponential relation...